ESCOLA: _____

NOME: _____

PROFESSOR: _____ DATA: ___/___/_____

SISTEMA DE NUMERAÇÃO DECIMAL

1 -

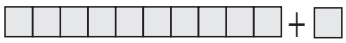

Observe.

= 11

D	U
1	1

1 dezena
1 unidade

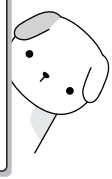

Agora é sua vez!

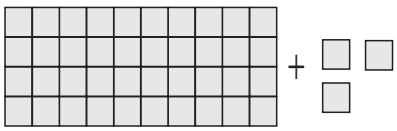

= ____

D	U

____ dezenas
____ unidades

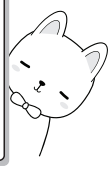

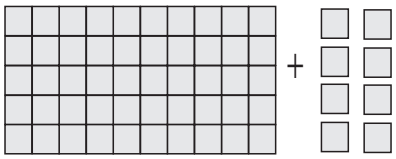

= ____

D	U

____ dezenas
____ unidades

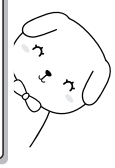

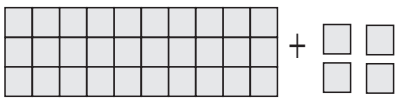

= ____

D	U

____ dezenas
____ unidades

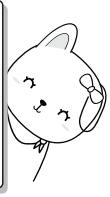

2 - Anote no quadro de ordens os numerais correspondentes.

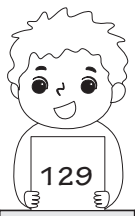

C	D	U

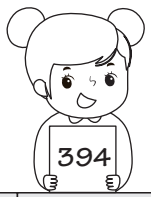

C	D	U

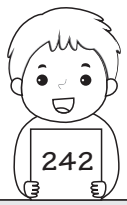

C	D	U